Ecolebooks.com

DISTINCTION NATIONAL EXAMINATION PANEL

a

SOCIAL STUDIES & RELIGIOUS EDUCATION

READ THESE INSTRUCTION' CAREFULLY

ha - grwent question booklet and a separat atswer shee 'he questur aper conta ' utons

2 Do any necessary rough work in this booklet

3. When you have chosen your answer, mark t or th **ANSWER** SHEET, *not* in thi question booklet

HOW TO USE THE **ANSWER** SHEET

4 Use an ordinary pencil only

5. Make sure you have written on the answer sheet

YOUR INDEX NUMBER
YOUR NAME
NAIF OF YOUR SCHOOL

0.By drawing a dark line inside the correct numbered boxes mark your full Index Number (i e. School Code Number and the three- figure Candidate's Number in the grid near the top of the answer sheet

7 Do not make any marks outside the brackets [

8 Keep the *sheet* as clean as possible and DO **NOT FOED** IT

9 - For each of the questions 1.90 four anwers are given The answers are lettered *A,B,CD.* {n each case only ONE of the four answers is correct, Choose the correct answer

10. On the answer sheet tie correct answer is to be shown by drawing a dark line inside tebox in which the letter you **have chosen** is **written**

Example

In the question paper.

31. The following are problems facing pastoral farming in Africa _ Which one is not?

DOWNLOAD MORE RESOURCES LIKE THIS ON ECOLEBOOKS.COM

STANDARD SEVEN

SEVENTH TRIAL - 2021

7

ROYAL

TIME: 2HR 15MINS

A Tsetse fly infestation
B. Drought
C. Population increase
D. Ranching

The correct answer is D.

(revenging) On the answer sheet

iL IA] [BI [CJ ID] E AI[BJ ICJD] EI IAJIB]IC PI LE IA] IB] IC) D)

In the thirdset, the box with the letter D printed in it is marked

11. YourdarklineMUSTbe within the brackets

12. For each question ONLY ONE bracket is to be marked in each offour bracke

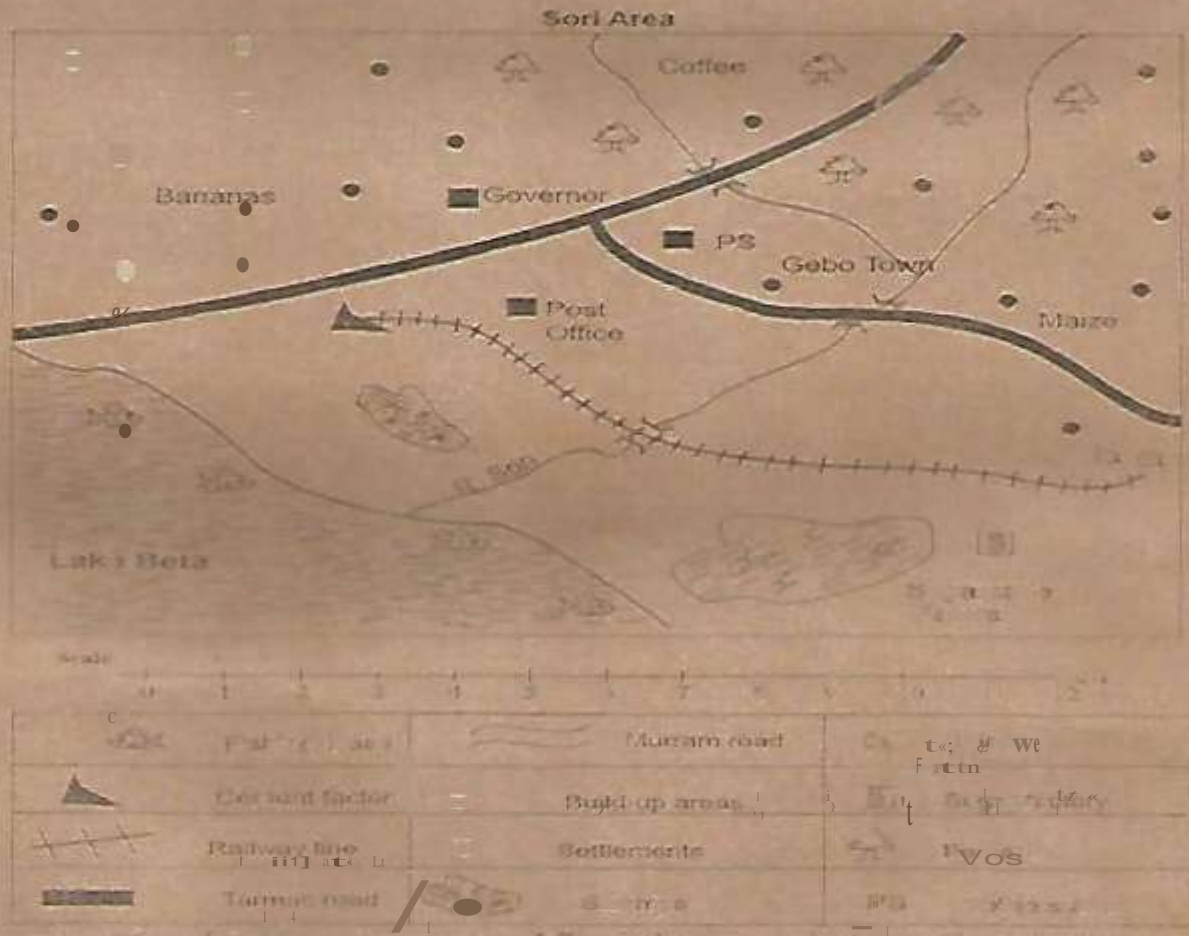

tudy the map of sori Area and answer questions f to 7

The general flow of River Somis fror
A North West P South West
North n North East

Vhich ot the tcllowit g is transported
tr the rahw line by the f to1v
ear the post c e
i Limestone area? pa
C Sugarcan
Wicl he of coffee
t ombinat ot
rownl or
4 { ype of soil in e Northern part of
Bananas B
Maze an C
Coffee
5 D Suoar.
The th
Sor! a e
B. volcanic so
C. ket for clay soi
I! location of the sugarcane factory
6 al e e not settles around
the area has flat land
B the area receives low rainfall
C. the area has dense forests
D. the area has swampy conditions

7 area f

is present site was mainly influenced by
, nearness to a railway in
8 availability of space
av ilability of mar'
D. r ness
Many people hav
the lake ecat

Ecolebooks.com

! e Bate is important in sort
because it is
A. a source of fish
B. an inland drainage feature
asource of rainfall
} sed for water transport
he following are haracteris:ic D
·hmatic · cion in Africa
Hot rainy seasons and cool dry
easons
Femoraure ange between 15c
nd 25c
ii)Annual rainfall i between 3280mm
and 2000mm
The climatic region described abovu
A. equtorial clmate
E rediterranean clmate
• savanah climat
D. sem desert mat
3 Which ne the { lowing Las :ems
L it a CISto:my ' CHI
A artag certihcate rued
B it is president by lan ides
Am~n cannot marry mon han on at
D dowry is not paid
10 The main henetit r petroleum mi
in
in Niaere is id a
A towns have been entbi»he
mining an
B itears the cour'ryfo In chalg
C. people have iz rated to live i
rang areas
D. roads have' en built lr rijr1

RE

DOWNLOAD MORE RESOURCES LIKE THIS ON ECOLEBOOKS.COM

11. The main reason for European scramble for colonies in Africa is that theywanted to

A. obat inrawmaterials from the continent

B. open up the continent for development

C bring christianity to Africa

D. end slave trade in Arica

1~ Tbe W'Hi!"ftl~~ ot iOntroH1110 alcoholism among the youth is through

A. offering employment to them

B. tking them to rehabilitation centres C. educating them on effect of alcohol D. arresting those who abuse alcohol

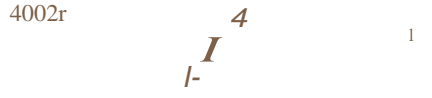

13 The diagram below show vegetation cover on a mountain

The vegetation marked X consist of

A scattered acacia trees and tali grass

B. dense evergreen forest

C dry scrubs and short grass

D, tough grass shrubs *and* flowers

14. The most development form of transport in Africa

A. railway transport

B. road transport

C. water transport

D. air transport

15. Which one of the following gr9Ups is *made* up pf Kwa speaking communities of *West Africa*

A Mainke Soninke, Bambara

B Mossi, Dagomba, Gurma

I 18. The following factors led to the ~xJinnsion-qi1he kinggern of *old* Ghana except

A. coining of Europeans to West Africa

B. wealth from Trans Saharan trade

C. *a* strong well- equipped army

D. favorable climatic conditions

19. The most favourable method of catching fish that live in the deep parts of te se is

A. puse-seining method

8. traiig method

C net drifting method

D. basket method

20. Which one of the following mountains were formed when land between faults was uplifted°

A. Mount Elon

B. Atlas mountains

C. Mount Ruwenzoni

D. Drankensburg mountains

21 The French used assimilation method to administer their colonies in order te make Africans

A. Accept colonial rule

B. acquirejobs in the colonies

C. acquire wealth

D. adopt trench way ot lite

22 Two pastoral communities have a conflict over grazing lands. The best method to solve th~ confiict is

A agree to share the pasture

B take th *case* to a couri of law

G one community to move out of the are

D. fight the grazing area

23. Which one of the following *was* an achievement of theorganization of African unity (OUA)?

A. li promoted the use of a common language

B. It struggled for independence of African countrie

DOWNLOAD MORE RESOURCES LIKE THIS ON ECOLEBOOKS.COM

C. Asante, Nzima, Wassa
D. Wolof, Fulani, Tukolor

16. The headteacher of a primary school performs the following duties except
parks A. chairing board of management country it
meetings
B teaching subjects in class
G chairing teacher staft meetings
D keeping school records

17 The following are requirement for growing certain crop
i) Weil distributed rainfall of 1000mm to 1500m
ii) co@/high land temporatgzgs
iii H ighgtt@d@ f over joometas
The requirements listed above favour the wi f
growing o
B. cloves
$@ b%Wei

C. It introduced a common currency in Africa
D. It stopped civil wars in Africa

24, Which one of the following game is corectly matched with the is located?

Game park	Country
A. Kruger	Tanzania
B Sel~u S	Uganda
C. Hwango	Zimbabwe
D. Bwindi	South Africa

55 he factor that discourages high pp latio n along the south – Wstcoast
p 'T setsetse mes
Dence wseu 2°
B. presence of swamps
C. Steep slopes in e area
i~iaii~ii>aS
EF a

rum

26 Which one of {he _fol! wing teasons caused the Babua and B~shilele :prising in Belgiumn Congo duty the colonial perio?

A. Forced labour in rubber plantations
B lack of employment for Africans
C High taxation on Africans
D. Inadequate provision cf education for Africans

27 \Which one of the following is a responsiblity of learners in the school management?

A. Peparing the achoo routins
B Taking can of school property
C. to·paria the hc l! udaef
D {Re·pc in th ' 1r :¢ lr ton«

3 heh one ft

1K

' l'

1 to nature

i tr n tt k ' oe /Witt Onie ol tie llowna u Africa e pence user! ondtiots?

A. 'etc .tot ica
r C trfdl' ,lit oi 'Al 411
c Niger delta in Neria
D. Oqaden region i Ethiopia

30. Which one ot the following statements about the political organ tion of [u San peopl in the pre-colonial period is true?

A. Decisions were made through eneral agreement
B Jing was succeed d by ius sisters on A council oi ders appointed chefs
D Th was a centralised systemof ;overrent

1 The introduction of mob telecommunication in Africa has mainly led to

movement ot people to {ov/
B. increase ir trading actvities
C. expars.ion of towns
D. expansion of road network

32 The diagram below shows a drainage feature

The drainage feature shown above

A alava dammed lake
g atar lak
C. a depressiona L'
D an OX-bow lake

33 The following are town in Africa

i} it is centrally located in the country
ii) It has fewindustries
iii) It is the administrative capital city
ivy} it lie: along the great North Road

[he town described above ls

\ Johannesburg agos
C Dodom: Addis Abab

4 Ky Lewanika collaborate w. 3mitish during the ion:al at s te wonted

1 u

y i

t l

i o corr ctly :

is fo1ind?

	Community	Countr
A	cw:mbund	Anqol
B.	Yoruba	Algeria
C.	Yao	Nigeria
	ethers	Mozambique

36 Karau moved from /s home it Murang'a ountry and started a shop in Uasin Gishu county. A month later the loca! people burnt his shop claiming he does not belong to the area The people abused hi freedom

A. movement B expression
C. association privacy

37 A similarity in the systems of Jovernment between Kenya and wazland is that

A. elections are held every five years
B some members of parliament are nominated
C. poltical parties are registered by the government

DOWNLOAD MORE RESOURCES LIKE THIS ON ECOLEBOOKS.COM

D. the head of state is elected by voters

38. Which one of the following groups of

Deposited materials

water body

countries is made up of members of the economic community of West Africa states (ECOWAS)?

A. Cameroon Congo Benin	B. Chad Niger Gabon
C. Nigeria Ghana Senegal	D. Togo Cameroon Gabon

9 Dtterent seasons on earth re caused by
A. changing phases ot the moon
B defl ction of winds
C the overhead sun along the tropics
D rotation of the earth

40. Which of the following is a problem facing fisting in inland wat~r bodies in Africa?
A Poor roads in fishing areas
B Presence of plants growing in fishing grounds
C Corpettic onals in fishing vessels from Europe
D scarcity r'on 11 foutd collectave

41. ich one orbility f. importhg tin a try

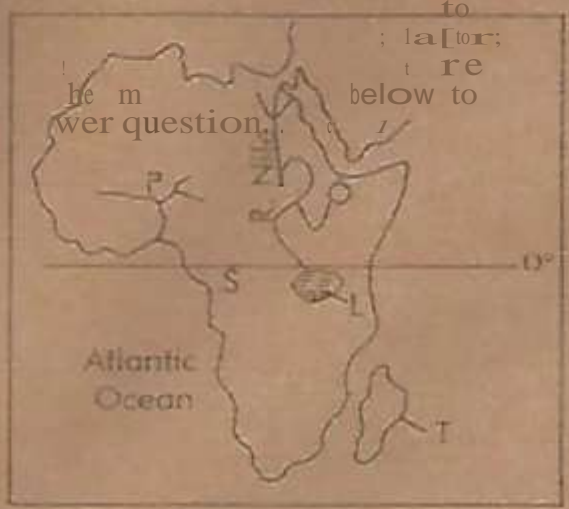

42 Use t ap of Africa l ans t 42 to 4u

43. Three of the following statements about the river marked P are corrected. Which one is not?
A. It carries the largest volume of water in Africa
B. Some sections flow through arid areas
C. it forms a delta at its mouth
D. it rises in plateau region

44. Which one of the following communities is found in the area marked S?
A. Dinka B. Balunda
C. Baganda D. Herero

45. The island country marked T was colonised by
A. Portugal B
C. Germany

46. The main economic importance of th lake marked Lis
A. It is a source of fish for export
B, it is used for inland water transport
C. it is a source of a river
D. it is a tourist attraction site

47 Africans in Zimbabwe used armed struggle to demand for independence because
A. white settiers do not want to leave the country
B. Aticans made their own weapons
C. Africans had strong leade:
D Other countries i Africa helped them

48. Which one of the followir taco las av red indu tries trn nt It oth Kewa d South#tr

49. Which one of the following is a member of the B ard of Management in a

Britain
D. France

o
coo}"
A Se4tor ten <'t
B class prefect
C. depty headteacher
D chair person
5p The interaction of different communitis in Africa has mainly contributes to
A increase in trading activities
B movement of people to towns
€ establishment of slums in towns
stablishment of new languages
r; Th» following are characteristics of mountains
i) *They are rocky*
ii) They are commonin plateau regions
iii) They are formed through erosion
The types of mountains describe above are
A. block mountains
fold mountains
C residuai mountains
D. voicanic mountais
52. Which one of the following dams is correctiy matched with the river it is found?

	Dam	River
A.	aswan	Volta
B.	Kariba	Zambezi
C.	Akosombo	Tan
D.	Kamburu	Nile

53. Trees are evergreen in the rainforest veetation zone beause
A there is rainfall throughouthe year
B. the trees have long roots
C the trees grow closetogether
D. the soil O which they grow is fertile.

DOWNLOAD MORE RESOURCES LIKE THIS ON ECOLEBOOKS.COM

54, The MAIN problem facing pastoral farming in Africa is
A. Keeping of too many animals
B. attacks on iv stock by wild animals
C. inadequate pasture in the dry seasons
. Inadequate marketfor beef products

55. Regional trade has benefited African countries through
A. introduction of common currencies
B. exchange of cultural practices
C. learning of new languages
D earning of foreign exchange from exports

56 Which one of the following African leaders led the struggle for independence inGhana?
A. Leopold Senghor
B. Gamal Abdel Nasser
C Robert Mugambe
D Kwame Nkurumah

57 Whch one of the following is a way of providing equal opportunities to person with speca *need*
A. Electing physically challenge people to the county assembly
B. forming political partiesfor them
C. resettling landless people
D. Solving confiicts through negotiation

58 Which one of the tollowing is. parliamentary election process in Kenya?s
A Election of the president by voters
B. swearing in of an elected governor
C Marking of ballot papers by voters
E appointment of cabinet secretaries

59. A member of the national Assembly loses a seat if the person—
A. is sent out of parliament by the speaker
B acquires dual citizenship
C is arrested by police officers
D goes out of the country

62. The relat ve or2brahamwho went with him to the land ot Canaan was
A. Lot B Terah
C.Laban p Ishmal

63. Moses went to live in the land of Median from Egypt because
A. he wanted to worship God on Mount Sinai
B. the israelites wr trues in Egypt
C he wanted to mar th daughter of Jethro
• he was afraid of the king of Egypt

64 When the Israelites reached the Red sea during the exodus they were afraid of
A. dying from thirst
B. snakes that were biting then
C the Egyptians army following them
D. presence of God on Mount Sinai

G5. Who led the Israelits to defeat the Amalekites during theexodus?
A. Aaron B Jushua
C. Gideon D Hr

66. Which ont of the following women ir Israel solved ses among the people A. Deborah B. Jezebe
cc. Ruth D Hannah

67 King Saul wanted to kill David bet ause

60. It is important for citizen to take part in election: in order to
A obev the laws of the country
B please their leader
C exercise their democratic tights
D make use of free time

CHRISTIAN EDUCATION

RELJ[OUS

61. Which one r @Gil@wing st~terent from the Genesis stories of creation shows that human being are special?
A 'They will have power over ail animals''
B. "Have many chi▮dren and fill the earth"
C. "It is not good forthe man to *live*alone"
D 'And now we will make human beings they will be like us and resemble us"

A. people were prasing Davu
B David and Jonathan Wet friend
C David as been anointed kin
p. he wanted to take davit's wite

68. "I *chose* you before I gave you life an before you were born " God spok these words *to*
A. Isaiah B Joe!
C. Micah D. Jeremiah

69 When prophet Elijah went to the town *of* Zarephath he
A. multiplied oil and flour of the lad
B called for fire from heaven
C floated an axe head
D. healed Naaman of leprosy

7″ Ty e announcement for a census te be taken during *the* {imne of the birth of Jesus was made by
A. Pontious Pilate
B King Herod
C. Caiphas, the high prest
D. emperor Augustus

71 Zacharih doubted angle Gabiels' message because
A. it was his first timeto speak to an angel
B. he was old and his wife was barren
C. he was burning incense in the temple
D. he *was* not married

7? ""oμ ~re my own dear son I -am pleased with you" (Luke 3.22) These words were said when Jesus
A. died on the cross

TD7 3oCAtCRF&IRE
PG6

DOWNLOAD MORE RESOURCES LIKE THIS ON ECOLEBOOKS.COM

B. was taken to heaven
C was fasting in the desert
D. was baptised

73. The two en who left their father in a boat and followed Jesus were

A. John and James

B Peter and Andrew
C Matthew and Philip

D Nathaniel and Thomas

74 The parable of Jesus that promotes good relations in the family is
A the ten young women
B the lost son
C the mustard seed
D the servant i the vineyard

75 hr teaching his disciples about who is the greatest iesns used
4 a{is B. a co
«. 1 hi D
7t Jc '' nisodt tu kt life n
A Bethsand P ethahage
C Bethwhom t ethany

Thu person who s ' red during the trail of Jesus b oil. te was
A Barabbas s
Barsabbas
C barnabas , bar- Jesu

'8 The day Jesus re are .te,d He first pp+ arad to
A le a B Mary Magdake
te D. Matt a

79 On the day of Pentecost the Jews accused the disciples of Jesus
A of working on the sabbath
t sinote av ta,
benna; drunk
; t tkig' aw {Ro:e
:h bno otthe i v Testament 'hat
. ties the acvires ti lowers

85. The parents of Cheptoo, a standard eight pupil wants her to get married after KCPE. The best action for her to take is
A. obey her paents

B
run aw a y from n«nae w«
h d met e
a n
man o

. inform the chief of the area
86 when christians donates food to famine victims they demonstrate
A. kindness B. honesty
C faithfulness D humility

87 Samuel was given extra money as change by a shopkeeper fter realising he returned the extra money. This shows
A humility B patence
C. honesty D loyalty

88 Which one of the following is a virtue christanity?
A. Pride B Wealth
C Tame D. Obedience

89 Christians ta part in tree planting n order to
A obey the laws of the country
B take cr of the environment

oi esui aiter ascesson s
John E Mar
!k D Acts

81 Which one of the following ts ait! of he Holy Spirit?
t t sh 1 = ;t!it
(Kindnes iijui
82 I traditional Amic uT t
wines are places wher
o ,ie.tied people in irg sacrifice
Ip c riucted
{ . stors are burr-u,
[initiation for the yr t,

3 intradt [illegible]

[illegible]

[illegible]

[illegible]

vitir her graves

C naming children utter them

D naming places after *them*

[illegible]

77. [illegible] was release [illegible] efore [illegible]

[illegible]

80. [illegible]

A [illegible]

C. [illegible]

[illegible]

B [illegible]

D. Fai[illegible]lness

[illegible] African communities [illegible]

A. origin B nature

C dwelling place D presence

84. Ancestors are best remembered in traditional African com[illegible]unities through

A. calling the name [illegible]uring worship

B. [illegible]

[illegible]

C gt timber from the trees

D please their leaders

90. Which one of the following values is the most important in a chwstan family?

A. Faithfulness B. Education

C Wealth D Prestige

SLAMIC RELIGIOUS EDUCATION

1. Which ne of the followq was the [illegible]rah tc ie revealed to prophet iohamad saw?

A-Ala B A!Maun

Al Fil DJ A!Kathan

The sutan of the Quran that says mann is violent in search for wealth s

Maun. Huraza

Aadiyat D. Keathat

3. Whoever performs Hajj and corrits mo il returns home iree trom sins like

A. amuslir B ababy

an angel D. a prophet

Who was the chief of Makkah uring + quest of +Ma tan?

[illegible] Abu Talib

[illegible] 'bu [illegible]urty

[illegible] th or of th fol sing pact [illegible] not [illegible] tor [illegible] n Surat!

taikkah [illegible] gyp

c Mad:na D Jent [illegible]em

Ramadhan discoverer th his» employee was HIV posilive Whal course of action should he have taken?

A. Report him to the nearest police

[illegible] tatton

C Dismiss him from work

62 [illegible]

A. [illegible] B.

C. [illegible]

6. [illegible]

C [illegible]

64. [illegible]

A Ab [illegible] B. [illegible]

C. Abu Jahal D. [illegible] S [illegible]an

65. Which one of the [illegible] is mentioned in Surah Thin?

A. [illegible] B. [illegible]

C. [illegible] D. [illegible]

66. [illegible]

B. [illegible]

C Inform all other employes *to* be careful.
D. Retain him in his position

67 The 24th prophet ot Allah(s.w) was
A. Isa B Mohammad
Daud D Nah

68 \VW;o among the following prophets received W W *on* mount Sinai
A Mohammad p Suitt an
C Ibrahim D use

69 Which on {h. following statement: sn. e about Idd prayer?
4 [th -tw e'
B d before
ther dhan or le ma
r lt s ertorn ' zfto = use

O Th main ssor tat w: an *le*arn {rom the story Nabii Nuh (as) ts
A humility B. arrogane
C pride D love

71 Which of the following sunnah {asts is observed 01 the 13th 14th and 15th of every month?
A. Ashura
B Sitat-Shawwal
C. Awyamu} batdl
D, Ta'sua

72 The eleventh month of 'he I.lam:c calender is known as
A Dhul-Hijah
B Maharar
C Shawwal
D. Dhul Qaad

73. How many Takbirahs are said in the first rakaat during Idd prayers.
A. Four B. Seven
C. Tnree D One

74 Whc among the following prophets used t fat *on* alternat days?
A, Dau B Ibrahim
C. Mohammad D Suleiman

75 Which one of the folowing *is* the main pillar of haj?
A Tawaaf B. Sa'ay
C. Aratat D. Sharing

76. Themain reason why the muslims lost n the battle of Uhud?
A. They disobeyed the prophet (s.a.w)
B. They were few in number
C. The Quraish were well equipped
D The muslims has little faith in Allah

77 Who among following companions of the prophet (s.e.w) advised him to dig a trench around Madina during the battle of Uhud?
A Salman Ai-farsy
B. Abdullah bin ubbay
C. Amr bin Al-nas
D Zubair bi Awwarm

78. Who arong the following people killed

Hamza durina" battle of Uhud'• A. Tuaim
8 Ammar C _ Abu Lulua
D \lahsh

79. The prophet of Allah (s w) who spoke at infancy was
A. Mohammad B Issa
C. Ibrahim t laud

80. During which: battle was e prophet (s.aW serousiy injured?
A. Badr B. Khandaq
C Uhud D Har

81 *Who* among the following wa leader of the Munafqun in Madina?
A. Abdullah bin ubbay
B. Abu Ouhat a
C Abdulla ubi
D. Mu: b on

82 How many vear ange Jibri k

A Kaabah sa
C Nabawi D Cuba

84. Who among the following angels of Allah(s.w) records good deeds?
A. Jibri! B Atid
C Raqib D Ridhwan

85. Three of the following are rites of Umrah except
A shav B Ihram
C Tawaa D Arafat

86. Who among the following uncles of the prophet (s.a.w) was cursed in the Quran by name?
A. Abulahab B Hamza
C. Abbas D Abu Talib

87 Which of the following faradh saiat has no sunnah baadiyah?
A Maghnib B Subh
C Isha D Dhuhr

88. The best way of caring for our environment is
A. burning all the rubbish
B. throwing all the litter in the river
C. clearing all the bushes around our homes
D cutting down all the tall trees

89. Which one of the following is the best to considerwhen marrying?
A. Beauty B. Wealth
C Family D. Religion

90. Who among the following noble women was the mother of prophet Isa (a.s)?
A. Maryam B Khadijah
C Asiya D. Amina

to reveal the Quran to the prophet (s.aw)?
A. 13yrs 0yr
C 23yrs Gyrs

83. Te first mos m i be history o! Islam w

DOWNLOAD MORE RESOURCES LIKE THIS ON ECOLEBOOKS.COM