APRIL HOLIDAY ENGLISH ASSIGNMENT – CLASS 6

Fill in the blank spaces numbered 1-15 using the best alternatives from the choices given.

Ompaye travelled to Mombasa to visit his _____ (1) brother Lerionka. _____ _____ (2) Ompaye_____ (3) in Kajiado, Lerionka worked _____ _____ (4) a sailor in Mombasa. When he alighted_____ (5) the bus, Ompaye took a matatu to the _____ (6). He _____(7) many large ships. _____ _____(8) were cargo ships and oil_____ (9). The sea was calm and Ompaye _____ (10) the gentle _____ (11) of the waves on the beach. _____ (12) to cross to Mombasa Island, Ompaye boarded a _____ (13). All the _____ (14) were asked to wear life jackets. Ompaye had never _____ _____ (15) a life jacket before.

	A	B	C	D
i.)	Old	olderly	elder	more older
ii.)	While	but	however	therefore
iii.)	Leave	live	was leaving	lived
iv.)	As	has	by	under
v.)	Of	for	from	out
vi.)	Habor	harbour	habour	harbor
vii.)	Sow	see	seen	saw
viii.)	The	their	they're	there
ix.)	Ship	tankers	canoe	cruise
x.)	Heard	herd	heared	had
xi.)	Roaring	lapping	howling	neighing
xii.)	In order	inorder	of course	incase
xiii.)	Ship	cruise	ferry	tug boat
xiv.)	Passengers	passangers	pasangers	pasengers
xv.)	Won	weared	worn	wore

Supply the correct question tag.

16. William dared not to go to school, _____

17. I am the winner, _____

Choose the correct sentence from the ones given.

DOWNLOAD MORE RESOURCES LIKE THIS ON ECOLEBOOKS.COM

18. a. mr maina and mrs maina comes to school always

    b. I goes to school by buse.

    c. The pupils went for holiday by a bus

DOWNLOAD MORE RESOURCES LIKE THIS ON ECOLEBOOKS.COM

d. we walk for hours everyday.

19. a. The bus driver has hang his coat.

b. The cat drunk all the milk.

c. He then swum all the way to the shores

d. The host called the guests one by one

Give one word that means the same as highlighted ones.

20. The youth **look up to** the leaders. _____

21. At the end of the journey she looked **worn out**. _____

Choose the alternative that means the opposite of the highlighted words.

22. The **servant** was very faithful. _____

23. The error the government made was **reversible**. _____

24. Some gases are **flammable**. _____

Choose the correct pronoun to fill in blank spaces.

25. That is the girl _____ mother is a nurse.

Which is the correctly spelt word.

26. a. deceive b. decieve c. dout d. Government

27. a. dissapoint b. occured c. suprise d. occurred

Choose the plural of the words in bold

28. The **goose** laid many large eggs. _____

29. The **child** finished the homework on time. _____

30. They took the **coffee berry** to the factory. _____

Complete the proverbs.

31. Birds of a feather _____

32. Better late _____

33. Every cloud _____

Choose the best verb to complete the sentences.

34. The furniture _____ painted. (was, were)

35. No news _____ good news. (is, are)

36. Bernard's shorts _____ dirty. (is, are)

DOWNLOAD MORE RESOURCES LIKE THIS ON ECOLEBOOKS.COM

Underline the nouns

37. The mechanic repaired our car.

DOWNLOAD MORE RESOURCES LIKE THIS ON ECOLEBOOKS.COM

38. Chepkemoi is singing.

39. My bicycle is new.

Write the collective nouns.

40. _____ of rabbits.

41. _____ of rats.

42. _____ of musicians.

Use the past tense of the verbs in brackets.

43. Salim _____ to school. (hurry)

44. Odhiambo _____ to the letter from Otieno. (reply)

45. My uncle _____ a letter. (receive)

Underline the adverb in each sentence.

46. Every pupil should write legibly.

47. It was cloudy yesterday.

48. Last evening, we received some visitors.

49. Some motorists drive carelessly.

DOWNLOAD MORE RESOURCES LIKE THIS ON ECOLEBOOKS.COM

KAZI YA LIKIZO YA APRILI KISWAHILI – DARASA LA SITA

Soma mtungo ufuatao kisha ujibu swali 1 mpaka 15, ukitumia jibu mwafaka.

Hati nadhifu ni hati safi. Ni mwandiko _____ (1) na matatizo _____ _____ (2). Herufi _____ (3) hutakiwa kuwa sawa. Kuna herufi za kuweka vitone: ni

_____ (4) vitone hivyo viwepo. Kama ni herufi _____ (5) kukunjwa chini au juu ya mstari _____ (6) kukunjwa. Baadhi ya herufi huwa na vistari juu, kwa _____ (7), vistari hivyo hupaswa kuwekwa. Mwandiko unatakiwa uwe

_____ (8) wastani _____ (9) mkubwa sana _____ _____ (10) mdogo sana, usomeke vilivyo. Haifai kuka _____ (11) au kufutafuta kazi iliyoandikwa. Mwandiko _____ (12) unavutia na _____ _____ (13) machoni hata kabla ya mtu kukisoma _____ (14) kilichoandikwa. Jifunze kuandika

_____ (15).

	A	B	C	D
1.	Isiyo	yasiyo	usio	usiwo
2.	Lolote	zozote	yoyote	yeyote
3.	Yote	zote	wote	lote
4.	Nzuri	vizuri	uzuri	zuri
5.	Za	la	ya	kwa
6.	Kunafaa	linafaa	zinafaa	tunafaa
7.	Hilo	hapo	hiyo	hivyo
8.	Kwa	ya	wa	na
9.	Isiwe	kusiwe	zisiwe	usiwe
10.	Tena	pengine	Zaidi	au
11.	Katakata	takata	kutakasa	takataka
12.	Nzuri	zuri	mizuri	mzuri
13.	Kupendeza	kupendwa	kupendesa	kupendea
14.	Hiki	hilo	kile	hiyo
15.	Mzuri	bora	viema	vyema

Jibu maswali haya ukizingatia maelezo.

DOWNLOAD MORE RESOURCES LIKE THIS ON ECOLEBOOKS.COM

16. Chombo cha usafiri kinachoweza kusafiria ndani ya maji huitwa? _____
17. Chombo cha kuwavushia wat una mizigo baharini na mitoni ni? _____
18. Gari la polisi la kubebea wahalifu huitwa? _____

DOWNLOAD MORE RESOURCES LIKE THIS ON ECOLEBOOKS.COM

19. Pendo anaringa kama? _____
20. Mkojo huhifadhiwa kwenye kifuko kinachoitwa? _____
21. Damu huchujwa na kiungo kiitwacho _____ au _____
22. Mshukiwa husimama wapi mahakamani? _____
23. Pwagu alipatikana na rununu aliyokuwa ameiba. Ilipelekwa mahakamani kama? _____
24. Bunduki ni kwa risasi kama vile _____ ni kwa kombora.
25. Kanzi la chuma la kujikinga vitani huitwa? _____
26. Mbu ni kwa malaria kama vile mbungó ni kwa? _____
27. Viroboto ni kwa Wanyama kama vile _____ ni kwa ndege.
28. 20,001 kwa maneno ni? _____
29. Shairi yenye mishororo mitatu huitwa? _____
30. _____ni sehemu ya pili ya mshororo.

Kamilisha sentensi zifuatazo ukitumia vivumishi vya pekee ulivyopewa katika mabano.

31. Mtoto _____ amekula chakula. (enyewe)
32. Miti _____ itakatwa. (o-ote)
33. Mahali _____kuna maji mengi. (-ote)
34. Mchezo _____ utanifurahisha. (-ote)
35. Miadi _____ itatolewa upesi. (enyewe)
36. Viumbe _____ vina uhai. (-ote)
37. Anaumwa na pua _____. (-ote)
38. Tutaogelea katika bahari _____samaki. (enye)
39. Mlango _____ umefungwa. (enyewe)
40. Mmenunua nguo _____ nyinyi. (ingine)

INSHA - UMUHIMU WA MAJI

_____

_____

_____

_____

_____

DOWNLOAD MORE RESOURCES LIKE THIS ON ECOLEBOOKS.COM

Ecolebooks.com

DOWNLOAD MORE RESOURCES LIKE THIS ON ECOLEBOOKS.COM

Ecolebooks.com

DOWNLOAD MORE RESOURCES LIKE THIS ON ECOLEBOOKS.COM

Mwandikie rafiki yako barua kumualika siku ya kusherehekea kuzaliwa kwako itakayofanyika wakati wa likizo.

DOWNLOAD MORE RESOURCES LIKE THIS ON ECOLEBOOKS.COM

Soma taarifa ifuatayo kisha ujibu swali la 41 mpaka 50.

Kuna aina mbalimbali za michezo. Baadhi ya aina hizi ni kama vile kuogelea, kandanda, masumbwi, miereka, kutupa kisahani, kuvuta jugwe, mpira wa vikapu, mbio za masafa mafupi na marefu.

Nchini Kenya michezo ya riadha inapewa umuhimu mkubwa shuleni, vyuoni, vyuoni vikuu na pia vitongojini. Serikali iliyopo inaipa michezo kipaumbele humu nchini. Jambo linalothibitishwa na kuwepo kwa idara maalum kuhusu michezo katika wizara ya utamaduni, michezo na Huduma za Jamii. Mchezo wa kandanda na mbio za masafa marefu za kuruka viunzi zimeifanya Kenya kufahamika kitaifa na kimataifa.

Wananchi wengi humu nchini hupuuza michezo pengine kwa kuwa wanachelea kushindwa na hawajayafahamu manufaa yake. Ni jambomuhimu kutambua kwamba michezo humpa mchezaji mazoezi ya viungo hivyo basi kuimarisha afya yake. Michezo vilevile humburudisha mhusika baada ya kusoma, na kufanya kazi kwa muda Mrefu bila kupumzika. Mashabiki wa michezo pia hujifurahisha na kupitisha wakati kwa kutazama michezo.

Licha ya manufaa hayo, michezo humletea mchezaji sifa na utajiri asiolalia wala kuuamkia. Wananchi waliokuwa wakata hohehahe, wamepatia umaskini kwaheri ya milele. Wamepanda ngazi kiuchumi na kitabaka. Wamenunua magari ya kifahari na kujenga majumba ya kifalme. Michezo pia hukuza uzalendo, nidhamu na adabu, hujenga urafiki kati ya wachezaji tofauti tofauti na vile vile mataifa mbalimbali.

Ili kuwafaidi raia kimichezo, serikali inapaswa kuunda taasisi ya kutafiti na kuimarisha michezo muhimu. Vile vile, kuwaajiri makocha waliohitimu kimichezo, kuanzisha elimu ya michezo, shuleni na vyuoni kutaimarisha michezo.ingefaa kwa serikali kuvikarabati viwanja vya kuchezea na pia kusaidia kuunda vilabu vya michezo vitongojini. Wananchi matajiri wanaweza kuwadhamini wachezaji chipukizi kimichezo.

Michezo ina manufaa kwa watu wote. Tuungane ili kukuza, kuendeleza na kuimarisha michezo nchini.

41. Michezo humu nchini ni _____

a) Michache sana
b) Ya aina mbalimbali
c) Ya kukimbia
d) Ya kandanda

42. Ni michezo ipi inapewa kipaumbele nchini? _____

a) Michezo ya vikapu
b) Mbio za masafa marefu

DOWNLOAD MORE RESOURCES LIKE THIS ON ECOLEBOOKS.COM

c) Michezo ya riadha

d) Michezo ya kitamaduni

43. Watu wengine wanapuuza michezo kwa sababu? _____

a) Hawajui manufaa yake

b) Hawawezi kushinda

DOWNLOAD MORE RESOURCES LIKE THIS ON ECOLEBOOKS.COM

c) Hawana watu wa kuwadhamini

d) Wao ni viwete

44. Michezo hufaidi kwa njia zifuatazo ila? _____

a) Kutajirisha mja

b) Kuimarisha urafiki wa kimataifa

c) Kuimarisha afya

d) Kutembelea nchi nyingine

45. Taasisi ya utafiti itasaidia vipi? _____

a) Kuimarisha michezo muhimu

b) Itawafaidi raia kimichezo

c) Kuajiri makocha waliohitimu

d) Kufanya watu waipende michezo

46. Michezo inaweza kuimarishwa vipi? _____

a) Kuwalipa wachezaji vizuri

b) Kuanzisha elimu ya michezo shuleni

c) Kusaidia mashabiki

d) Kukuza uzalendo baina ya wananchi

47. Kuchelea kushinda ni? _____

a) Kuchelewa kushinda

b) Kushinda ukiwa umechelewa

c) Kuchelewa kushinda

d) Kuhofu kushindwa

48. Michezo miwili iliyoifanya Kenya kusifika kimataifa ni? _____

a) Kandanda na mbio za masafa marefu

b) Mbio za masafa mafupi na soka

c) Kuogelea na mbio za masafa marefu

d) Mbio za masafa marefu na kuruka viunzi

49. Kuipa michezo kipaumbele ni? _____

a) Kuipa michezo kipau cha mbele

b) Kuipatia michezo zawadi

c) Kuiweka michezo mbele ya kipawa

DOWNLOAD MORE RESOURCES LIKE THIS ON ECOLEBOOKS.COM

d) Kuiweka michezo katika nafasi ya kwanza

50. Kichwa kinachofaa habari hii Zaidi ni? _____

a) Michezo shuleni
b) Michezo iliyo muhimu
c) Faida ya riadha
d) Michezo nchini

DOWNLOAD MORE RESOURCES LIKE THIS ON ECOLEBOOKS.COM

APRIL HOLIDAY MATHEMATICS ASSIGNMENT – CLASS 6

1. Write nine Hundred ninety nine Thousands, nine Hundred and ninety nine in symbols.

2. What is the place value of digit 8 in 876543?

3. Work out: 392750 + 267059 =

4. Round off 6807484 to the nearest thousands.

5. Find the G.C.D. of 20, 28 and 40.

6. Find the perimeter of a triangle whose sides measure 16cm, 12cm and 20cm.

7. In Thika town, the number of street children has reduced from 5823 to 1796. How many street children have found a home?

8. Change 5 ¼ into improper fraction.

9. Work out 0.0678 X 12

10. Work out 18.64 + 2.08

11. Find the value of 3 X 4 ¼

12. Work out: $3\frac{1}{6} + 2\frac{1}{6}$

13. Shiko used 1 ½ litres of milk and ¾ litres of water to make tea. How many litres was the mixture?

14. Write $\frac{4}{1000}$ as a decimal.

DOWNLOAD MORE RESOURCES LIKE THIS ON ECOLEBOOKS.COM

15. Write XLIV in numerals.

16. Simplify 14k + 14m - 6m – 7k

17. Which is the correct product of prime factors of 42?

a. 2 X 21 b. 2 X 3 X 7

c. 3 X 7 X 4 d. 6 X 7

18. There are 27 pupils in class. If $\frac{1}{3}$ of them are girls, how many boys are there?

19. Find the perimeter of a rectangular field whose area is $84cm^2$ and the width is 7cm.

20. How many minutes are there in 7 ½ hours?

21. What is the next number in the pattern?

17, 21, 25, 29, _____

22. What is the total value of 4 in 14382?

23. The area of a rectangular field is $156m^3$. Its length is 13m, what is its width?

24.

	Km	m	cm
	16	420	18
+	4	640	54

25. Work out: 3019 X 23

26. How many $\frac{1}{4}$ litres are in 12 litres?

27. Divide 575 by 25

DOWNLOAD MORE RESOURCES LIKE THIS ON ECOLEBOOKS.COM

28.

	Kg	g
	12	356
X		8

29. Write 0.24 as a fraction.

30. Peter went to bed at 9.00pm. He slept for 8 hours. What time did he wake up?

31. Work out $4\frac{5}{6} - 1\frac{5}{9}$

32. Simplify $\frac{45}{81}$

33.

	Km	m
	6	350
X		9

34. Solve X:

X - 7 =28

35. Which number comes before 18900?

36. Jack bought two packets of milk each containing 500ml. How many litres of milk did he buy?

37. Find the square root of 289.

38. What is the product of square of 10 and square of 11?

39. Work out 2.854 X 10.

40. Change 2.5m into centimetres.

DOWNLOAD MORE RESOURCES LIKE THIS ON ECOLEBOOKS.COM

41. Mid-term break took 5 days. How many hours did it take?

42.

	Weeks	Days
	3	6
X		4

43. Simplify $\frac{42}{48}$

44. Find the L.C.M. of 12 and 18.

45. Solve $3x + 12 = 48$

46. Work out $7\frac{1}{7} \div \frac{5}{7}$

47. Work out $9\frac{1}{3} \div 10\frac{1}{2}$

48. Find the reciprocal of $5\frac{2}{3}$

49. Work out: $\sqrt{1\frac{7}{9}}$

DOWNLOAD MORE RESOURCES LIKE THIS ON ECOLEBOOKS.COM

Ecolebooks.com

APRIL HOLIDAY SCIENCE ASSIGNMENT – CLASS 6

1. Draw a well labelled diagram to show a convection box. (5 marks)

2. Draw a diagram to show how to carry out the experiment to investigate the process of photosynthesis. (5 marks)

3. List down three methods of grazing.
   a) _____
   b) _____
   c) _____
4. Using diagrams, differentiate between paddocking and strip grazing. (5 marks)

5. List down four types of soil erosion.
   a) _____
   b) _____

DOWNLOAD MORE RESOURCES LIKE THIS ON ECOLEBOOKS.COM

c) _____

d) _____

DOWNLOAD MORE RESOURCES LIKE THIS ON ECOLEBOOKS.COM

6. Draw a well labelled diagram of a periscope and state its use. (10 marks)

7. Draw a well labelled diagram to show composition of air. (5 marks)

   b. State the uses of each air in 7 above.

      i.) _____

      ii.) _____

      iii.) _____

8. State four uses of force.

   a) _____

   b) _____

   c) _____

   d) _____

9. List down four waterborne diseases

   i.) _____ iii.) _____

   ii.) _____ iv.)_____

   b. State down signs and symptoms of each disease above.

DOWNLOAD MORE RESOURCES LIKE THIS ON ECOLEBOOKS.COM

i.) _____

ii.) _____

iii.) _____

iv.)_____

v.) _____

vi.)_____

vii.) _____

viii.) _____

DOWNLOAD MORE RESOURCES LIKE THIS ON ECOLEBOOKS.COM

ix.)_____ xi.)_____

x.) _____ xii.) _____

10. State the best way to control malaria.

_____

11. **Using diagrams**, differentiate between irregular reflection and regular reflection.

12. What is refraction? _____

_____

13. Write down steps followed to model the solar system according to their order.

a. _____ d. _____

b. _____ e. _____

c. _____ f. _____

14. Using diagrams, differentiate between a monocot and dicot.

15. Differentiate between wind pollinated flower and insect pollinated flower. (5 marks)

DOWNLOAD MORE RESOURCES LIKE THIS ON ECOLEBOOKS.COM

16. Write down six emotional changes that occur in boys and girls during adolescence.

a) _____ d) _____

b) _____ e) _____

c) _____ f) _____

17. Which diseases cause itching of the bowels.

_____ _____

18. Draw a well labelled diagram to investigate how light travels.

19. The male reproductive cells in human beings are called? _____

20. Non-green plants lack? _____

DOWNLOAD MORE RESOURCES LIKE THIS ON ECOLEBOOKS.COM

APRIL HOLIDAY SOCIAL STUDIES ASSIGNMENT – CLASS 6

1. Name two major rivers in Somalia that drain into the Indian Ocean.

   _____ _____

2. The highest mountain in Sudan is called? _____
3. The three tributaries of River Nile are _____, _____ and _____.
4. The swamp found along the White Nile in Sudan is called? _____
5. Most parts of Eastern Africa are covered by? _____
6. State three countries in E.A. that are crossed by the Equator.

   _____ _____ _____

7. Bilesha plains are found in which country? _____
8. Ewaso Nyiro North drains in _____ while Ewaso Nyiro South drains in _____.
9. Eastern Africa lies on latitudes _____ _____and longitudes _____ _____.
10. Tarn lakes are also called _____lakes.
11. Block mountains are also called? _____
12. The highest volcanic mountain in E.A. is _____
13. The highest block mountain in E.A. is _____
14. The main longitude is called? _____
15. The largest country in Eastern Arica is _____
16. Imaginary lines that run from West to East are called? _____
17. The water body found to the North East of Eastern Africa is called? _____
18. State three countries that border Eastern Africa to the south.

    _____ _____ _____

19. The Equator divides the earth into two equal halves called _____
20. State five landlocked countries in Eastern Africa.

DOWNLOAD MORE RESOURCES LIKE THIS ON ECOLEBOOKS.COM

a) _____ d) _____

b) _____ e) _____

c) _____

21. There are _____ degrees of latitudes in the northern hemisphere.

22. The earth has a total of _____ degrees of longitudes.

DOWNLOAD MORE RESOURCES LIKE THIS ON ECOLEBOOKS.COM

23. Air pressure is measured by an instrument called? _____
24. The lake that is shared by three countries in eastern Africa is called? _____
25. State three rivers that drain into lake Turkana.

    _____ _____ _____
26. Tanzania lies to the _____ of Kenya.
27. Rift valley is formed through a process called? _____
28. The total area of Eastern Africa is approximately _____
29. Countries that have no coastline are said to be _____
30. The main line of Latitude is called? _____
31. The source of river Nile is _____
32. The physical feature found at the border of Tanzania and Mozambique is called?

    _____
33. _____colour is used on a map to show mountain peaks.
34. _____colour is used to show plains on a map.
35. The physical feature shared by most countries in Eastern Africa is called?

    _____
36. Most mountains on the floor of Rift Valley were formed through which process?

    _____
37. When lava flows into a valley and blocks a water channel, a _____ lake is formed.
38. Eastern Africa is divided into how many relief regions? _____
39. State the three branches of the Great Rift Valley in E.A.

    _____ _____ _____
40. Lake Tana is found in _____ country, while River Tana is found in _____ country.
41. The lines that form when the rocks of the earth break are called? _____
42. The smallest relief region in Eastern Africa is known as? _____
43. Areas near large water bodies receive _____ rainfall while the highlands experience _____ rainfall.
44. State three cash crops that grow in cool and wet climate.

DOWNLOAD MORE RESOURCES LIKE THIS ON ECOLEBOOKS.COM

_____ _____ _____

45. A land breeze occurs during _____ while a sea breeze occurs during the _____
46. The country with the longest coastline is _____
47. The newest country in Eastern Africa is _____
48. Lake Kyoga is found at the floor of Rift Valley. Is it true or false? _____ _____
49. Blue Nile has its source in lake _____
50. Mt. Kinyeti is found in which country in eastern Africa? _____

DOWNLOAD MORE RESOURCES LIKE THIS ON ECOLEBOOKS.COM

Ecolebooks.com

APRIL HOLIDAY C.R.E. ASSIGNMENT – CLASS 6

1. Adam and Eve ate the forbidden fruit mainly because _____
   _____
2. God created human beings mainly to _____
3. Christians take care of their bodies mainly because _____
   _____
4. Write three examples of undesirable emotions.
   _____ _____ _____
5. Noah was the son of _____
6. The native land of Abraham was _____
7. Prophet _____ was thrown in a lion's den.
8. The book that explains the work of the early believers is known as _____
9. Write three physical changes found in both boys and girls.
   a) _____
   b) _____
   c) _____
10. The parable that Jesus gave to talk about good neighbourhood was _____
    _____
11. The Bukusu community of Western Kenya call their God _____
12. King David was talented in _____
13. God called Abraham mainly because _____
14. The sons of Naomi and Elimelech were _____ and _____
15. Jesus was named at _____ years.
16. The parents of Joseph, who was sold were _____
17. Jesus met Zacchaeus in _____
18. People who travel to other countries to spread the Gospel are called _____
19. Who preached during the day of Pentecost? _____
20. After resurrection, Jesus appeared to two of His disciples on their way to?
    _____
21. The commandment that has a promise is _____

DOWNLOAD MORE RESOURCES LIKE THIS ON ECOLEBOOKS.COM

22. _____was responsible for the killing of John the Baptist.

DOWNLOAD MORE RESOURCES LIKE THIS ON ECOLEBOOKS.COM

23. The disciples of Jesus who went with Him during transfiguration were _____ and _____
24. Jesus washed His disciples' feet to show _____in _____
25. Happy are the pure in heart _____
26. The two people who died as a result of lack of honesty were _____ and _____
27. Jesus showed He had power to forgive sins when He _____ _____
28. The only prophetic book in the New Testament is _____
29. The first miracle to be performed in the early Church was _____ _____
30. People in Traditional African Society worship in shrines mainly because? _____ _____

Tr. Mbogo

DOWNLOAD MORE RESOURCES LIKE THIS ON ECOLEBOOKS.COM