GET MORE RESOURCES LIKE THIS ON ECOLEBOOKS.COM

PRIMARY SIX MATHEMATICS LESSON NOTES FOR TERM I 2020

SET CONCEPTS

REVIEW OF THE P.5 WORK

- **Complement of sets and shading regions of complement.**
- **Finding number of subsets and proper subsets.**
- **Simple application of sets.**

Week Two lesson 1 and 2

APPLICATION OF SUBSETS

Finding the number of elements when given the number of subsets or proper subsets

Examples

1. Given that set A has 16 subsets. How many members has set A?

$2^n =$ N$^{o.}$ of subsets

$2^n = 16$

$2^n = 2^4$

$N = 4$

2	16
2	8
2	4
2	2
	1

Set A has 4 elements $16 = 2^4$

2. Given that set Z has 63 proper subsets. Find the number of elements in set Z.

$2^n - 1 =$ N$^{o.}$ of subsets

$2^n - 1 = 63$

$2^n - 1 + 1 = 63 + 1$

$2^n = 64$

$2^n = 2^6$

$N = 6$

2	64
2	32
2	16
2	8
2	4
2	2

GET MORE RESOURCES LIKE THIS ON ECOLEBOOKS.COM

GET MORE RESOURCES LIKE THIS ON ECOLEBOOKS.COM

1

Set Z has 6 elements $64 = 2^6$

MK mtcs bk 7 page 2 – 4, MK mtcs bk 6 page 16, Fountain Primary mtcs bk 6 page 13 – 14.

Week Two lesson 3 and 4

Drawing and representing information on a Venn diagram

1.

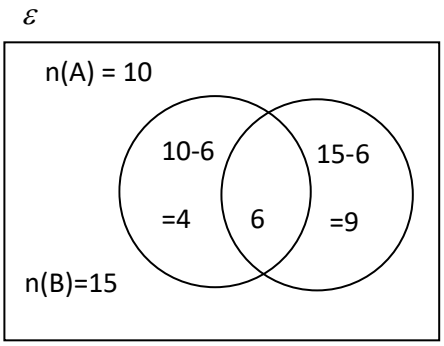

Given that n (A) = 10, n (B) =15 and n (AnB) = 6.

Represent the above information on a Venn diagram.

a) Find

i) n(A – B)
= 10 – 6
= 4

b) Find;

i) n(B-A)

= 15 – 6

= 9

c) Find n(AnB)[1]

= 4 + 9

= 13

Mk Primary Mathematics Bk 6 page 23.

2.

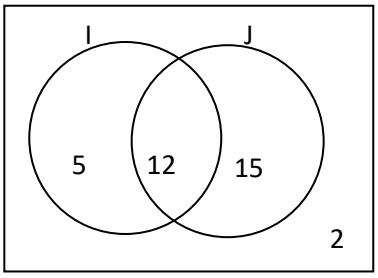

Study the Venn diagram below and use it to answer the questions that follow.

Find

GET MORE RESOURCES LIKE THIS ON ECOLEBOOKS.COM

GET MORE RESOURCES LIKE THIS ON ECOLEBOOKS.COM

a) n(I)

= 12 + 5

= 17

b) n(J)

= 12 + 15

= 27

c) $n(InJ)^1$

= 5 + 15

= 20

MK mtcs Bk 6 page 25.

Week Two lesson 5 and Week Three lesson one

Application of sets

1. In a class of 50 pupils, 20 like English (E), 28 like Science (S), x like both subjects while 7 do not like any of the two subjects.

a)

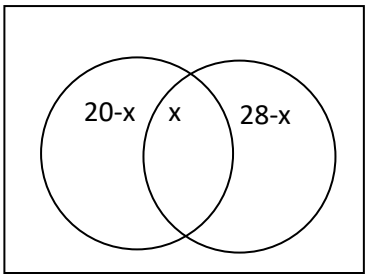

Represent the above information on the Venn diagram below.

$n(\varepsilon)=50$

b) How many pupils like both subjects?

7 + 20 – x + x + 28 – x = 50

27 + 28 – x = 50

55 = x = 50

55 -55 – x = 50 – 55

$$\frac{-x}{-1} = \frac{-5}{-1}$$

X = 5

c) Find the number of pupils who like only one subject.

= (20 – x) + (28 – x)

= (20 – 5) + (28 – 5)

15 + 23

38 pupils

MK mtcs Bk 6 page 29, Understanding mtcs Bk 6 page 14, Fountain Primary mtcs Bk 6 page 16.

GET MORE RESOURCES LIKE THIS ON ECOLEBOOKS.COM

GET MORE RESOURCES LIKE THIS ON ECOLEBOOKS.COM

Week three lesson 2 and 3

Probability

This is how likely something is to happen. It's the chance of an event or something happening.

Examples

1. Given that uncle Tom will visit us next week. What is the probability that he will visit on a day starting with letter "T"?

   Sample space = {Monday, Tue, Wed, Thur, Fri, Sat, Sun}

   Expected outcomes = {Tue, Thur}

   Probability (T) = $\frac{n(possible\ outcome)}{n(sample\ space)}$

   Or $\frac{n(Desired\ chance)}{Total\ chance}$

   Probability = $\frac{2}{7}$

2. If a coin is tossed at once. What is the probability of a Head showing up?

   Probability (H) = $\frac{\text{n (Desired outcome)}}{\text{Total outcome}}$

   $= \frac{1}{2}$

3. If a die is tossed once, what is the probability that a number greater than 2 will show up?

   Sample space = {1, 2, 3, 4, 5, 6}

   Numbers greater than 2 = {3, 4, 5, 6}

   Probability (H) = $\frac{\text{n (Desired outcome)}}{\text{Total outcome}}$

   $= \frac{4}{6}$

Mk bk 6 page 30, MK bk 7 page 191, fountain Primary mtcs bk 6 page 20.

Week Three lesson 4

Application of probability

GET MORE RESOURCES LIKE THIS ON ECOLEBOOKS.COM

GET MORE RESOURCES LIKE THIS ON ECOLEBOOKS.COM

Examples

1. The probability of picking a red pen out of a bag is $\frac{3}{5}$. What is the probability of picking a blue pen from the same bag?

$$\text{Probability} = 1 - \frac{3}{5}$$

$$= \frac{5}{5} - \frac{3}{5}$$

$$= \frac{5-3}{5}$$

Probability (Blue pen) = $\frac{2}{5}$

2. In a bag there are 3 red cards, 4 green cards and 5 Blue cards. What is the probability of picking a blue card from the bag?

$$\text{Probability} = \frac{n(Desiredchance)}{Totalchance}$$

$$= \frac{5}{(3+4+5)}$$

Probability (Blue) = $\frac{5}{12}$

Week Three lesson 5

<u>WHOLE NUMBERS</u>

<u>REVIEW OF P.5 WORK</u>

- Place values and values of whole numbers up to millions.
- Writing figures in words up to millions.
- Rounding off whole numbers.
- Roman numerals up to 2000.

Week Four lesson 1,2,3 and 4

<u>Expanding numbers using powers or exponents.</u>

<u>Examples.</u>

1. Expand 345692 using powers of base ten

$$(3x10^5)+(4x10^4)+(5x10^3)+(6x10^2)+(9x10^1)+(2x10^{0})$$

GET MORE RESOURCES LIKE THIS ON ECOLEBOOKS.COM

GET MORE RESOURCES LIKE THIS ON ECOLEBOOKS.COM

2. Using powers of base ten expand 475.

$(4x10^2)+(7x10^1)+(5x10^0)$

3. Find the expanded number when given $(9x10^4) + (1x10^3) + (7x10^2) + (3x10^1) + (5x10^0)$

(9x10x10x10x10) + (1x10x10x10)+ (7x10x10)+ (3x10)+ (5x1)

90000 + 1000 + 700 + 30 + 5

91735

Week Four lesson 5

OPERATION ON WHOLE NUMBERS

REVIEW OF P5 WORK

- **Review on addition, subtraction, multiplication and division of whole numbers.**

Week four Lesson 1,2 and 3.

BASES

Addition and subtraction of Bases

1. Add

232_{four}
$+\ 123_{four}$

2. Add

563_{eight}
$+\ 347_{eight}$

3. Subtract

212_{three}
-121_{three}

4. Subtract

333_{five}
$-\ 244_{five}$

Week four lesson 4

Changing from one base to another.

Examples

1. Change 112_{three} to decimal base or base ten.

$1^2\ \ 1^1\ \ 2^0{}_{three}$ OR 112_{three}

GET MORE RESOURCES LIKE THIS ON ECOLEBOOKS.COM

GET MORE RESOURCES LIKE THIS ON ECOLEBOOKS.COM

Ones

Threes

Three threes

$(1x3^2) + (1x3^1) + (2x3^0)$

1x3x3 + 1x3 + 2x1

9 + 3 + 2

14_{ten}

(1x3x3) + (1x3) + (2x1)

9 + 3 + 2

14_{ten}

2. Convert 212_{four}

From base four ⟶ Base ten ⟶ Base five

212_{four}

one

fours

four fours

(2x4x4) + (1x4) + (2x1)

32 + 4 + 2

$= 38_{ten}$

	Base	Nº	Rem
	5	38	3
	5	7	2
	5	1	1
		0	

123_{five}

Week Five lesson 5 and Week Six lesson 1

Finding the unknown base

1. Find the value of x

$21_x = 13_{ten}$

$21_x = 13_{ten}$

Ones

x

(2xX) + (1x1) = 13

2x + 1 = 13

2x + 1 – 1 = 13 – 1

GET MORE RESOURCES LIKE THIS ON ECOLEBOOKS.COM

GET MORE RESOURCES LIKE THIS ON ECOLEBOOKS.COM

$$\frac{2x}{2} = \frac{12}{2}$$

$$x = 6$$

∴ X is base six

2.

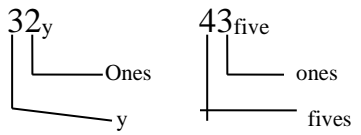

Calculate the value of y in $32_y = 43_{five}$

$(3xy) + (2x1) = (4x5) + (3x1)$

$3y + 2 = 20 + 3$

$3y + 2 = 23$

$3y + 2 - 2 = 23 - 2$

$$\frac{3y}{3} = \frac{21}{3}$$

$y = 7$

∴ y is base seven

Mk mtcs Bk 7 page 37.

Fountain primary mtcs Bk 6 page 231.

Week Five lesson 2

Standard or Scientific notation

- The standard form leaves only one digit to the side of the whole numbers.
- That one digit must be a counting number.
- The new decimal fraction should be multiplied by the power of 10.
- When the standard form is worked out, it should give the original number.

Examples

1. Express 1489 in standard or scientific notation.

   $1\ 4\ 8\ 9 = 1.489 \times 10^3$

2. Express 43006 in scientific notation.

   $4\ 3\ 0\ 0\ 6 = 4.3006 \times 10^3$

3. Write 0. 0 0 4 5 3 in standard form.

   $0.00453 = 4.53 \times 10^{-3}$

GET MORE RESOURCES LIKE THIS ON ECOLEBOOKS.COM

GET MORE RESOURCES LIKE THIS ON ECOLEBOOKS.COM

4. What is 0.8945 in scientific notation?
$0.8945 = 8.945 \times 10^{-1}$

MK mtc Bk 7 page 50.
Week Five lesson 3

INDICES

Laws of indices

Given a^b a is the base
b is the power / index / exponent

NB 1: The first law of Indices

The first Law of indices states that when multiplying powers of the same base, keep the base constant and add the powers.

Examples

1. Simplify $4^2 \times 4^5$
$= 4^2 \times 4^5$
$= 4^{(2+5)}$
$= 4^7$

2. Simplify $P^3 \times P^6$
$= P^3 \times P^6$
$= P^{(3+6)}$
$= P^9$

NB 2: The second law of Indices.

The second Law of indices states that when dividing powers of the same base, keep the base constant and subtract the powers.

1. Simplify $6^7 \div 6^3$
$= 6^{7-3}$
$= 6^4$

2. Simplify $12^9 \div 12^7$
$= 12^{9-7}$
$= 12^2$

Week six lesson 4 and 5

NB 3: The law of Indices.

The third Law of indices states that when equating power of the same base, we ignore the base and equate the powers.

Examples

GET MORE RESOURCES LIKE THIS ON ECOLEBOOKS.COM

GET MORE RESOURCES LIKE THIS ON ECOLEBOOKS.COM

1. Solve for x in

$2^x = 2^5$

$\therefore x = 5$

2. Solve for y in $3^y = 27$

$3^y = 3^3$

$y = 3$

3	27
3	9
3	3
	1

$27 = 3^3$

3. Solve $2^x \times 3^3 = 108$

$2^x \times 3 \times 3 \times 3 = 108$

$2^x \times \frac{27}{27} = \frac{108}{27}$

$2^x = 4$

$2^x = 2^2$

$x = 2$

MK mtcs Bk 6 page 7, 53 - 54

MK mtcs Bk 6 page 95

Week Seven lesson 1 and 2

NUMBER PATTERNS AND SEQUENCES

REVIEW OF P.5

- **Types of numbers.**
- **Squares and square roots of numbers.**
- **L.C.M and G.C.F of numbers.**
- **Representing prime factors on the Venn diagram**

Week Seven lessons 2, 3 and 4

Relationship between LCM and GCF and the product of the numbers

Product of the numbers = LCM x GCF

1. Given that the LCM of 16 and y is 48 and their GCF is 4. Find the value of y.

Product of numbers = LCM x GCF

$16 \times y = 48 \times 4$

$\frac{16y}{16} = \frac{48x4}{16}$

$y = 3 \times 4$

$y = 12$

GET MORE RESOURCES LIKE THIS ON ECOLEBOOKS.COM

GET MORE RESOURCES LIKE THIS ON ECOLEBOOKS.COM

2. The product of the two numbers is 60 and their GCF is 6. Find their LCM.

LCM x GCF = Product of the numbers

LCM x 6 = 60

$$\frac{6xLCM}{6} = \frac{60}{6}$$

LCM = 10

Primary mtcs for Uganda bk 6 page 52.

Week eight lesson1

<u>Application of LCM</u>

Examples

1. Find the smallest number that can be exactly divided by 6 or 8 leaving a remainder of 3.

LCM of 6 and 8.

M_6 = {6, 12, 18, 24, 30…}

M_8 = {8, 16, 24, 32, 40 …}

Number = LCM + Remainder

= 24 + 3

= 27

2. What is the smallest number of pancakes that can be shared among 8 0r 9 boys leaving a remainder of 5 pancakes?

M_8 = {8, 16, 24, 32, 40, 48, 56, 64, 72…}

M_9 = {9, 18, 27, 36, 45, 54, 63, 72, 81...}

Number = LCM + Remainder

GET MORE RESOURCES LIKE THIS ON ECOLEBOOKS.COM

GET MORE RESOURCES LIKE THIS ON ECOLEBOOKS.COM

= 72 + 5

= 77 pancakes

3. At Bako Primary school, two bells are rung at intervals of 30 minutes and 40 minutes respectively to change lessons.

a) After how many hours will the bells be rung together?

LCM of 30 and 40

2	30	40
2	15	20
2	15	10
3	15	5
5	5	5
	1	1

LCM= 2 x 2 x2 x 3 x 5

= 8 x 15

= 120 minutes

60 minutes = 1 hour

I minute = $\frac{1}{60}$ hr

120 minutes = $\frac{120}{60}$ hr

= 2 hours

The two bells will be rung after 2 hours.

b) If the bells were first rung together at 8:15am. At what time will they be rung together again?

	Hrs		Mins
	8	:	15am
+	2	:	00
	10	:	15am

They will be rung at 10:15am.

Primary mtcs for Uganda Bk 6 page 53.

Week eight lesson 2and 3

GET MORE RESOURCES LIKE THIS ON ECOLEBOOKS.COM

GET MORE RESOURCES LIKE THIS ON ECOLEBOOKS.COM

Divisibility test

1. Test for 9

A number is divisible by 9 if sum of the digits is divisible by 9. Examples 198: 1+9+8= 18 and 18 is divisible by 9.

2. **Test for 11**

A number is divisible by 11 if the difference between the sum of the digits in even places and the sum of the digits in the odd places is 0 or divisible by 11.

Example 743589

743589: Sum of numbers in the odd position = 7+3+8= 18.

Sum of numbers in the even position = 4+5+9= 18

The difference between the sum of numbers in the even and odd places is 18 – 18= 0

Therefore 743589 is divisible by 11.

Week eight lesson 4

CONSECUTIVE COUNTING, WHOLE, EVEN, ODD NUMBERS

EXAMPLES

1. The sum of 3 consecutive counting or natural number is 93. What are these numbers?

Let the 1st counting number be a.

1st	2nd	3rd	SUM
a	a + 1	a + 2	93

$a + a + 1 + a + 2 = 93$

$a + a + a + 1 + 2 = 93$

$3a + 3 = 93$

$3a + 3 - 3 = 93 - 3$

$\frac{3a}{3} = \frac{90}{3}$

$a = 30$

1st	2nd	3rd
a 30	a + 1 30 + 1	a + 2 30 + 2

GET MORE RESOURCES LIKE THIS ON ECOLEBOOKS.COM

GET MORE RESOURCES LIKE THIS ON ECOLEBOOKS.COM

	31	32

∴ the numbers are 30, 31 and 32.

2. Find the four consecutive even numbers whose sum is 172.
Let the 1st even number be y.

1st	2nd	3rd	4th	SUM
y	y + 2	y + 4	y + 6	172

$$y + y + 2 + y + 4 + y + 6 = 172$$
$$y + y + y + y + 2 + 4 + 6 = 172$$
$$4y + 12 = 172$$
$$4y + 12 - 12 = 172 - 12$$
$$\frac{4y}{4} = \frac{160}{4}$$
$$y = 40$$

1st	2nd	3rd	4th
y 40	y + 2 40+2 42	y + 4 40+4 44	y + 6 40+6 46

∴ The numbers are 40, 42, 44 and 46.

3. The total of 3 consecutive odd numbers is 69. Find the range of these numbers.

Let the first no. be x.

1st	2nd	3rd	Total
x	x + 2	x + 4	69

$$x + x + 2 + x + 4 = 69$$

GET MORE RESOURCES LIKE THIS ON ECOLEBOOKS.COM

GET MORE RESOURCES LIKE THIS ON ECOLEBOOKS.COM

$x + x + x + 2 + 4 = 69$

$3x + 6 = 69$

$3x + 6 - 6 = 69 - 6$

$\frac{3x}{3} = \frac{63}{3}$

$x = 21$

1st	2nd	3rd
x 21	x + 2 21 + 2 23	x + 4 21 + 4 25

∴ The numbers are 21, 23 and 25.

Mk mtcs Bk 6 page 76-86.

Fountain mtc Bk 6 page 68.

Week eight lesson 5 and Week nine lesson1

More about consecutive counting, odd, even numbers

1. The sum of the consecutive even numbers is 54. Find the numbers, given that y is the largest number.

1st	2nd	3rd	Total
y - 4	y - 2	y	54

$y-4 + y-2 + y = 54$

GET MORE RESOURCES LIKE THIS ON ECOLEBOOKS.COM

GET MORE RESOURCES LIKE THIS ON ECOLEBOOKS.COM

$y + y + y - 4 - 2 = 54$

$3y - 6 = 54$

$3y - 6 + 6 = 54 + 6$

$\frac{3y}{3} = \frac{60}{3}$

$y = 20$

1st	2nd	3rd
y – 4 20 – 4 16	y – 2 20 – 2 18	y 20

The numbers are 16, 18 and 20.

2. The median of 3 consecutive even numbers is n. find the number if their total is 24.

1st	2nd	3rd	Total
n - 2	n	n + 2	24

$n - 2 + n + n + 2 = 24$

$n + n + n + 2 - 2 = 24$

$\frac{3n}{3} = \frac{24}{3}$

$n = 8$

1st	2nd	3rd
n-2 8 – 2	n 8	n + 2 8 + 2

GET MORE RESOURCES LIKE THIS ON ECOLEBOOKS.COM

GET MORE RESOURCES LIKE THIS ON ECOLEBOOKS.COM

6		10

$\therefore$ The numbers are 6, 8 and 10.

Week nine lesson 2

GET MORE RESOURCES LIKE THIS ON ECOLEBOOKS.COM