KAMPALA JUNIOR ACADEMY

LOWER WORK TEST II 2020

PRIMARY SEVEN

MATHEMATICS

Time allowed: 2 hours 30 minutes

Index No. | | | | | | | | | |

Candidate's Name: _____

Candidate's Signature: _____

School Name: _____

Read the following instructions carefully:

1. The paper has **two** sections: **A** and **B**
2. Section **A** has 20 short questions (40 marks)
3. Section **B** has 12 questions (60 marks)
4. Answer **ALL** questions. All answers to both Sections A and B must be written in the spaces provided.
5. All answers must be written using a blue or black ball point pen or ink. Diagrams should be drawn in pencil.
6. Unnecessary alteration of work may lead to loss of marks.
7. Any handwriting that cannot be easily read may lead to loss of marks.
8. Do **not** fill anything in the boxes indicated for Examiner's use only.

FOR EXAMINER'S USE ONLY

FOR EXAMINER'S USE ONLY		
Qn. No	**MARK**	**SIGN**
1 – 10		
11 – 20		
21 – 30		
31 – 32		
TOTAL		

GET MORE RESOURCES LIKE THIS ON ECOLEBOOKS.COM

SECTION A: (40 MARKS)

1. Work out: 10 x 12

2. Expand 634 using values.

3.

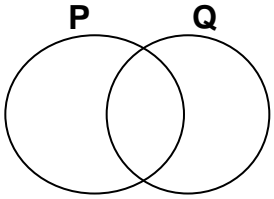

Shade Q′ in the diagram below.

4. Multiply: 5 x 3 = _____
Draw groups to find the answer.

5.

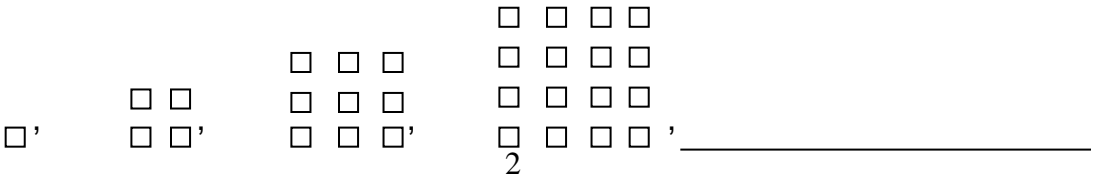

How many squares are in the next grouping in the pattern?

GET MORE RESOURCES LIKE THIS ON ECOLEBOOKS.COM

GET MORE RESOURCES LIKE THIS ON ECOLEBOOKS.COM

_____ _____ _____ _____ _____

6.

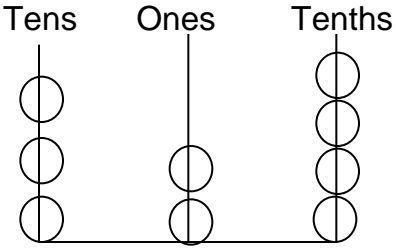

What number is shown on the abacus below?

_____

7. 24 pencils cost Shs. 6000. How many dozens of pencils can one buy with Shs. 18000?

8.

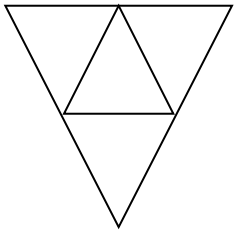

Name the solid figure whose net is shown below.

9. Express $\frac{1}{50}$ as a decimal fraction.

10. The average of 3, 8, 12, x, 15 and 18 is 11. Find the value of x.

GET MORE RESOURCES LIKE THIS ON ECOLEBOOKS.COM

GET MORE RESOURCES LIKE THIS ON ECOLEBOOKS.COM

11. A thief broke into our house at eight minutes to mid-night. Express this time in a 12 hour clock system.

12. Solve: If a = 8 and b = 6, find the value of $\frac{ab}{2b}$

13.

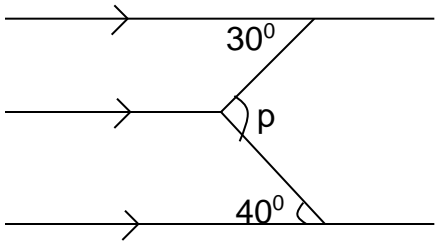

Calculate the value of angle p

.

14. Given that this cup 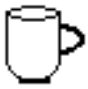 can hold 2.5 litres, draw such cups which will hold 15 litres.

GET MORE RESOURCES LIKE THIS ON ECOLEBOOKS.COM

GET MORE RESOURCES LIKE THIS ON ECOLEBOOKS.COM

15. Simplify: $1\frac{1}{5} \times \frac{5}{6}$

16. Simplify: $^{-}6 + {}^{-}2 + {}^{+}8$

17. Maria is standing facing South East direction. If she turns anti-clockwise through an angle of 135^0, in which direction will she face?

GET MORE RESOURCES LIKE THIS ON ECOLEBOOKS.COM

GET MORE RESOURCES LIKE THIS ON ECOLEBOOKS.COM

18. Solve: $3(p - 2) = 6$

19. In a school of 900 pupils, 55% are boys. How many girls are there?

20. Multiply: 4 x 7 = _____(finite 8)

SECTION B: (60 MARKS)

21. Given that n(M) = 25, n(N) = 20 and $n(M \cap N) = 8$.
    (a)

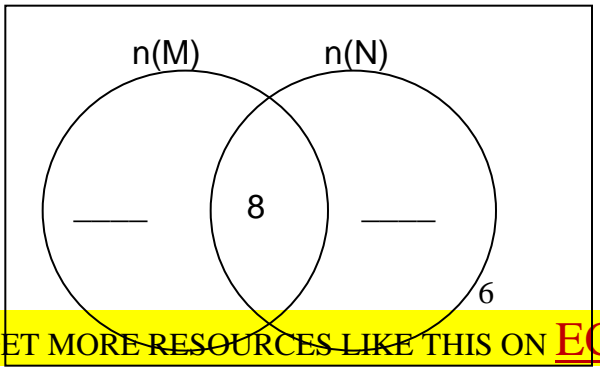

Represent the information on the venn diagram below. *(2 marks)*

GET MORE RESOURCES LIKE THIS ON ECOLEBOOKS.COM

GET MORE RESOURCES LIKE THIS ON ECOLEBOOKS.COM

(b) Find: (i) $n(N - M)$ *(1 mark)*

(ii) $n(M - N)$ *(1 mark)*

(iii) $n(M \cup N)$ *(1 mark)*

22. (a) Solve: $3(y - 2) - 4(y - 2) = 7$ *(3 marks)*

(b) A farmer is thrice as old as his daughter. Their total age is 60 years. How old is the daughter. *(2 marks)*

23. Complete the magic square below. *(6 marks)*

18		16

GET MORE RESOURCES LIKE THIS ON ECOLEBOOKS.COM

GET MORE RESOURCES LIKE THIS ON ECOLEBOOKS.COM

	15	
14		

24.

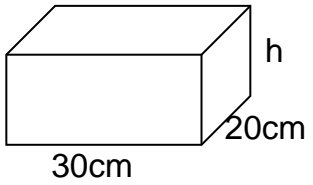

The figure below is a rectangular tin whose volume is 3.6 litres.

(a) Find the value of h. *(3 marks)*

(b) Find the area of its base. *(2 marks)*

25 (a) The cost of a pen and a book are in the ratio of 5:3 respectively. If a pen costs Sh. 21000; What is the cost of a book? *(2 marks)*

GET MORE RESOURCES LIKE THIS ON ECOLEBOOKS.COM

GET MORE RESOURCES LIKE THIS ON ECOLEBOOKS.COM

(b) 45 out of 50 pupils in Primary Seven like Maths. The rest like English. What percentage of the pupils like English? *(2 marks)*

26. Using a ruler, a pencil and a pair of compasses only, construct a square with side 6cm and measure the length of the diagonal. *(6 marks)*

27 Mariam went shopping and bought the following items;

2 loaves of bread at Shs. 3500 per loaf.

½ kg of meat at Shs. 8000 per kg.

GET MORE RESOURCES LIKE THIS ON ECOLEBOOKS.COM

GET MORE RESOURCES LIKE THIS ON ECOLEBOOKS.COM

½ litre of cooking oil at Shs. 1500.

750 gm of rice at Shs. 4000 per kg.

(a) How much money did she spend? *(4 marks)*

(b) If she was given change of shs. 1500, how much money did she go with? *(1 mark)*

28.

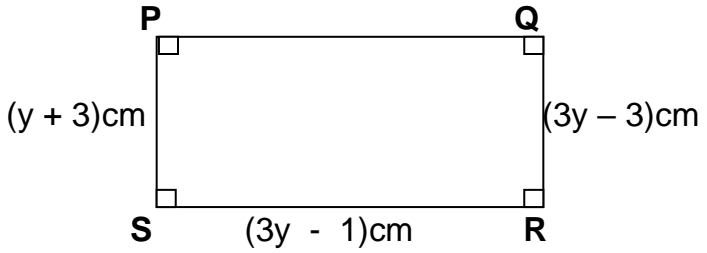

Use the figure below to answer the questions that follow.

(a) Find the value of y. *(2 marks)*

(b) Calculate the area of rectangle **PQRS**. *(3 marks)*

GET MORE RESOURCES LIKE THIS ON ECOLEBOOKS.COM

GET MORE RESOURCES LIKE THIS ON ECOLEBOOKS.COM

(c) Find length of $\overline{PR}$. *(1 mark)*

29. Simplify:

(a) 2.36 - 8.4 + 9.07 *(2 marks)*

(b) $\left(\frac{3}{5} - \frac{1}{3}\right) \div \frac{1}{5}$ *(2 marks)*

30 A car takes 3 hours to cover a certain journey at 60km/hr but it takes only 2 hours to return through the same distance. Calculate average speed for the whole journey. *(5 marks)*

GET MORE RESOURCES LIKE THIS ON ECOLEBOOKS.COM

GET MORE RESOURCES LIKE THIS ON ECOLEBOOKS.COM

31.

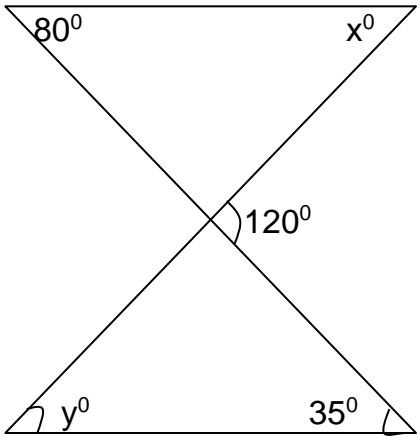

Study the diagram below and use it to answer questions that follow.

(a) Calculate the value of angle x. *(2 marks)*

(b) Calculate the value of angle y. *(2 marks)*

32.

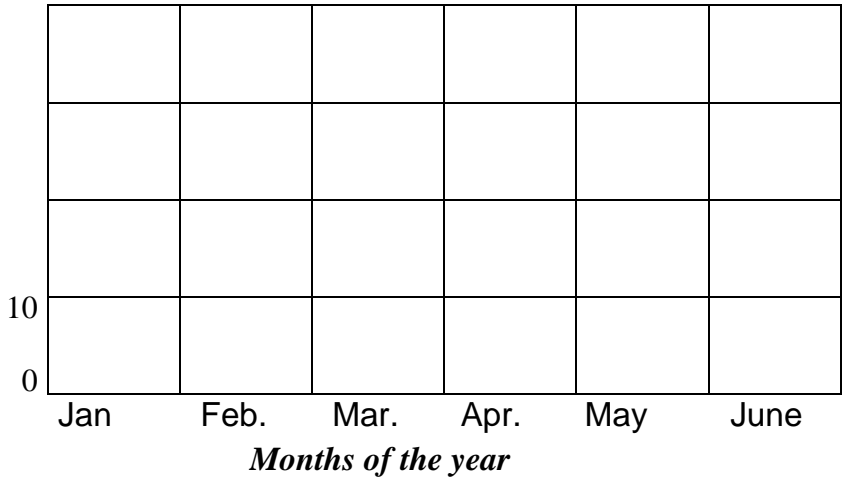

The table below shows malaria patients who reported at a certain hospital in the first half of the year.

Months of the year	Jan	Feb.	Mar.	Apr.	May	June
Number of patients	50	30	25	30	40	65

Number of patients

GET MORE RESOURCES LIKE THIS ON ECOLEBOOKS.COM

GET MORE RESOURCES LIKE THIS ON ECOLEBOOKS.COM

(a) Complete the vertical axis. *(1 mark)*

(b) Draw a bar graph to represent the information. *(2 marks)*

(c) If each patient was paying Sh. 20000 for consultation, how much money did the hospital collect in June? *(2 marks)*

Good Luck

GET MORE RESOURCES LIKE THIS ON ECOLEBOOKS.COM